









# FARM COUNT

COUNT AND WRITE THE NUMBER OF ANIMALS IN EACH PEN.




# FARM COUNT






COUNT AND WRITE THE NUMBER OF ANIMALS IN EACH PEN.





# ANIMALS ON THE FARM

HOW MANY OF EACH ANIMAL IS THERE? COUNT AND GRAPH EACH TYPE.







**WHICH ANIMAL IS BIGGEST?**



**WHICH ANIMAL IS SMALLEST?**




**WHICH ANIMAL IS LONGEST?**







Sheep



Pig



Goat



Cow