VALENTINE'S DAY COUNT

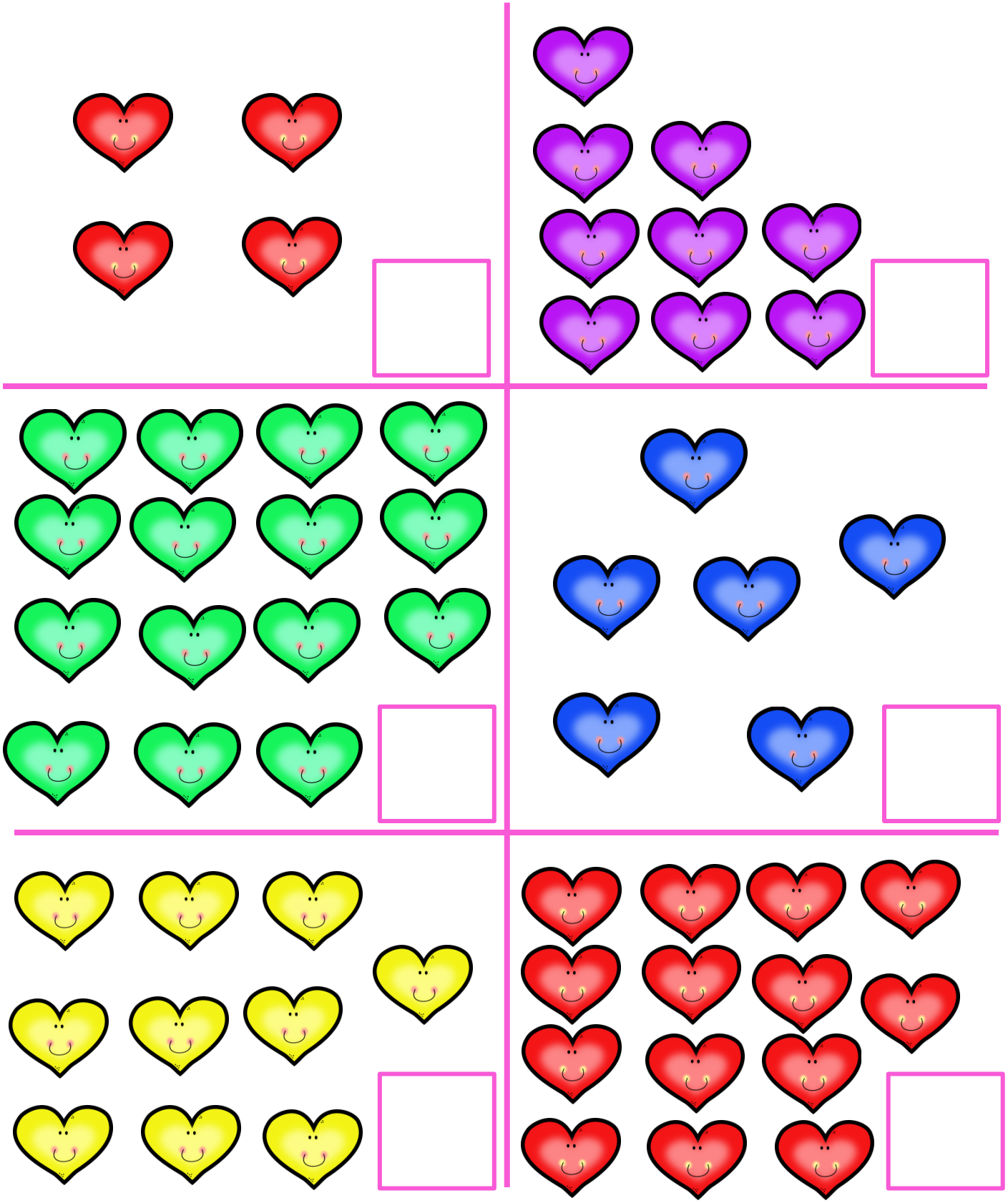

COUNT AND WRITE THE NUMBER OF HEARTS IN EACH SQUARE.

VALENTINE'S DAY COUNT

COUNT AND CIRCLE THE CORRECT AMOUNT OF GIFTS IN EACH SQUARE.

5

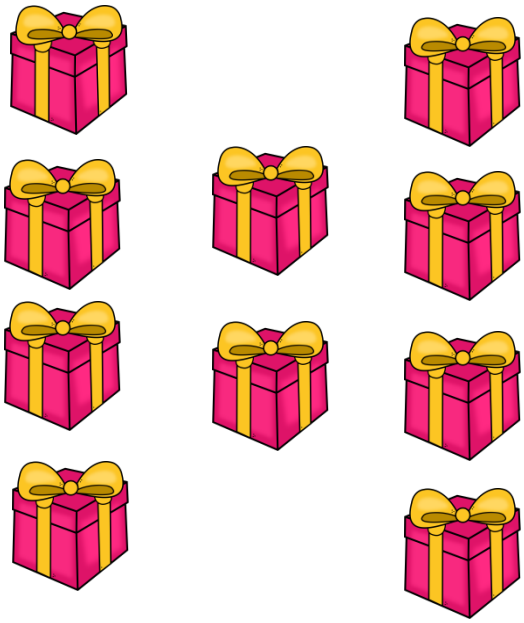

9

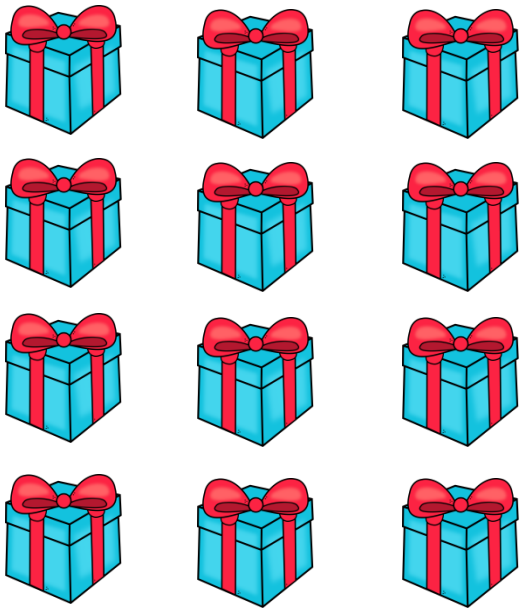

7

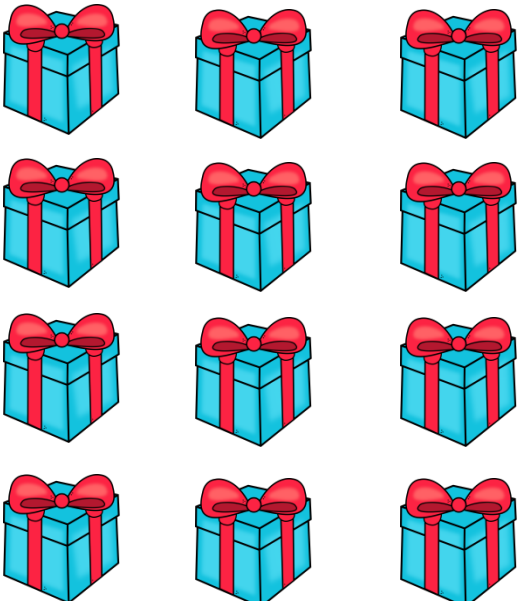

3

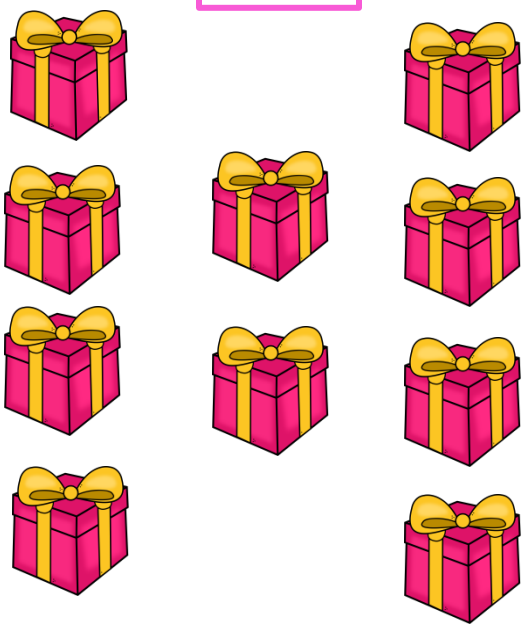

VALENTINE'S DAY PATTERNS

COMPLETE THE PATTERNS

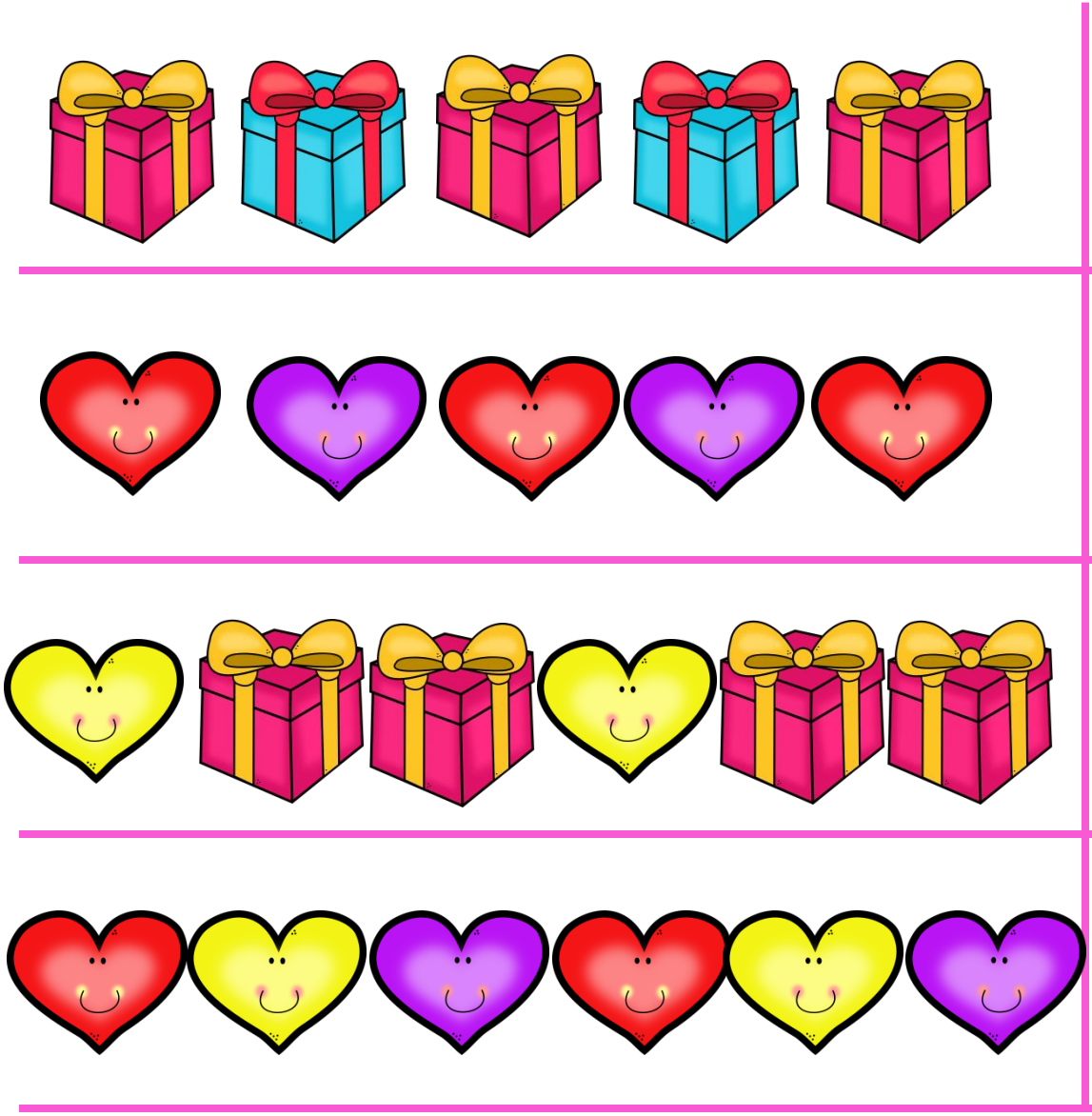

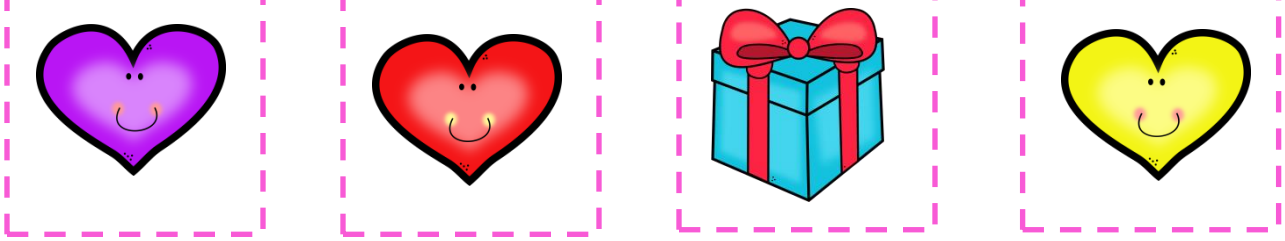

VALENTINE'S DAY COUNT AND GRAPH

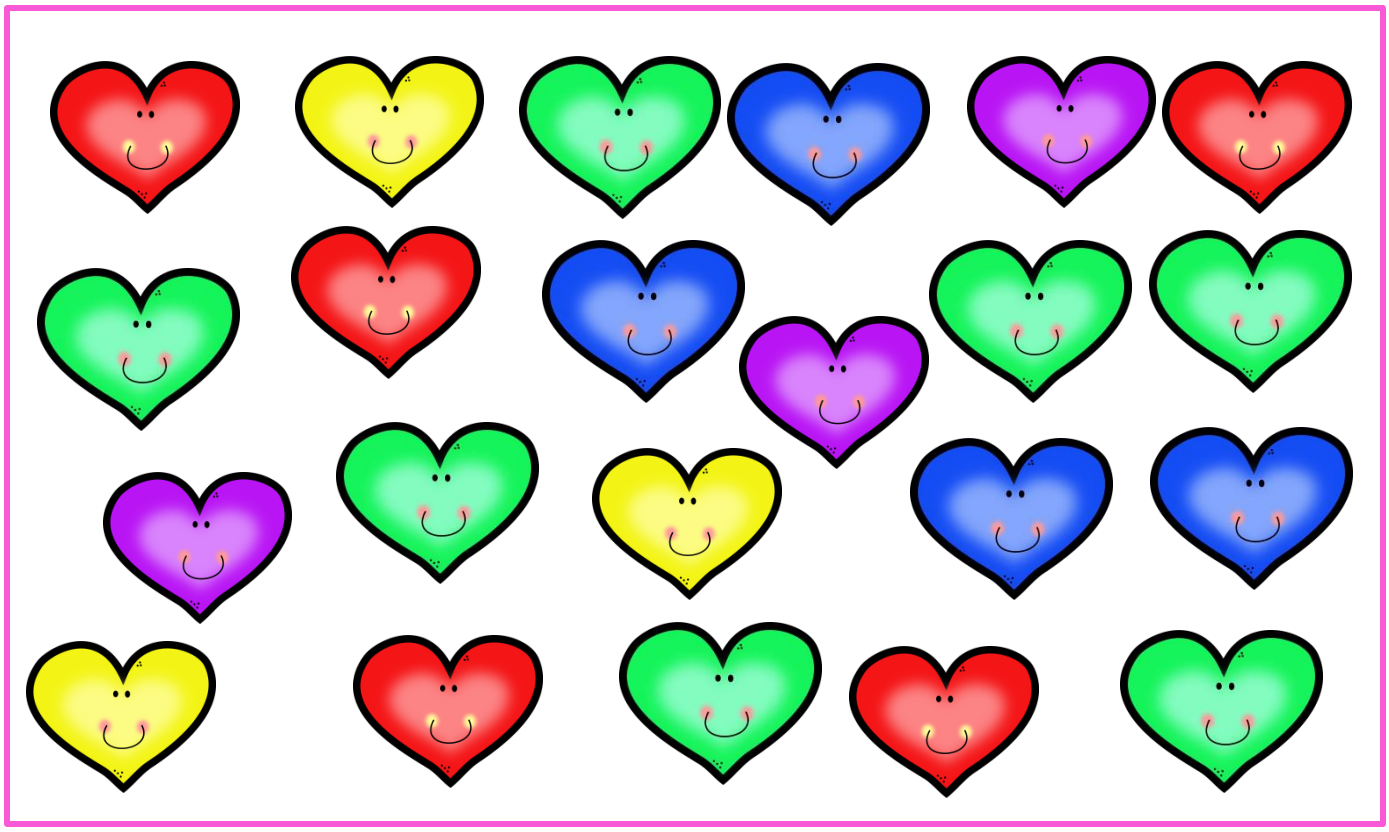

COUNT AND COLOR TO MAKE A GRAPH.
